4.3.21

I can identify halves of whole numbers

Correct or not correct

Picture	Statement	Correct or not? Explain…
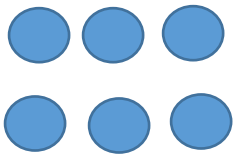	Half of 6 is 3	
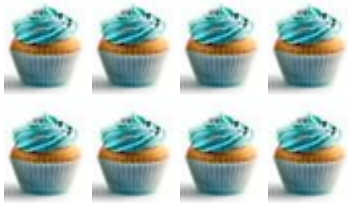	Half of 8 is 9	
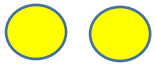	Half of 2 is 1	
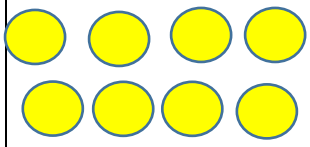	Half of 8 is 4	
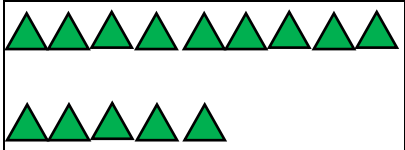	Half of 14 is 7	
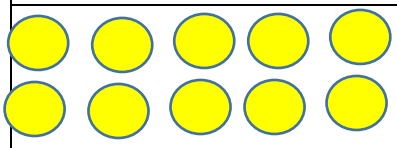	Half of 10 is 9	
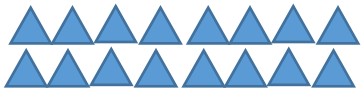	Half of 16 is 8	
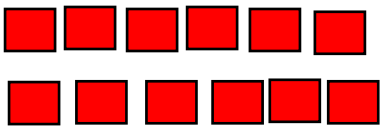	Half of 12 is 3	